Bholu 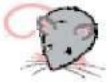 **has eaten a part of the shawl of Binni's mother.**
Look at the picture and help Binni in matching which piece is of the same pattern.

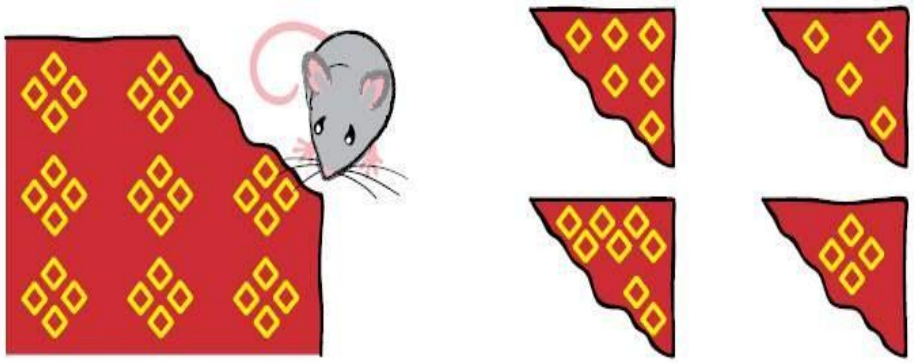

Answer:

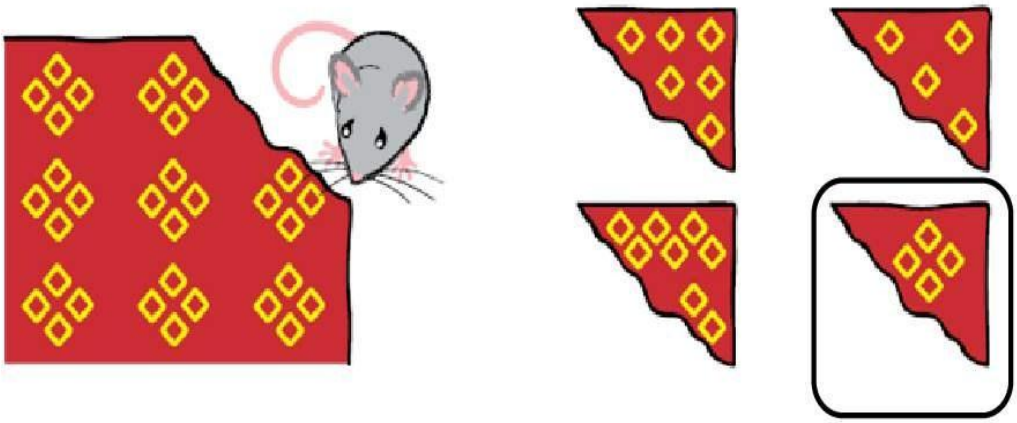

Question: 2

Madhav wants to make a pattern on a gate using 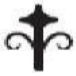 **.**
Can you guess which of these cannot be formed with this?

Answer:

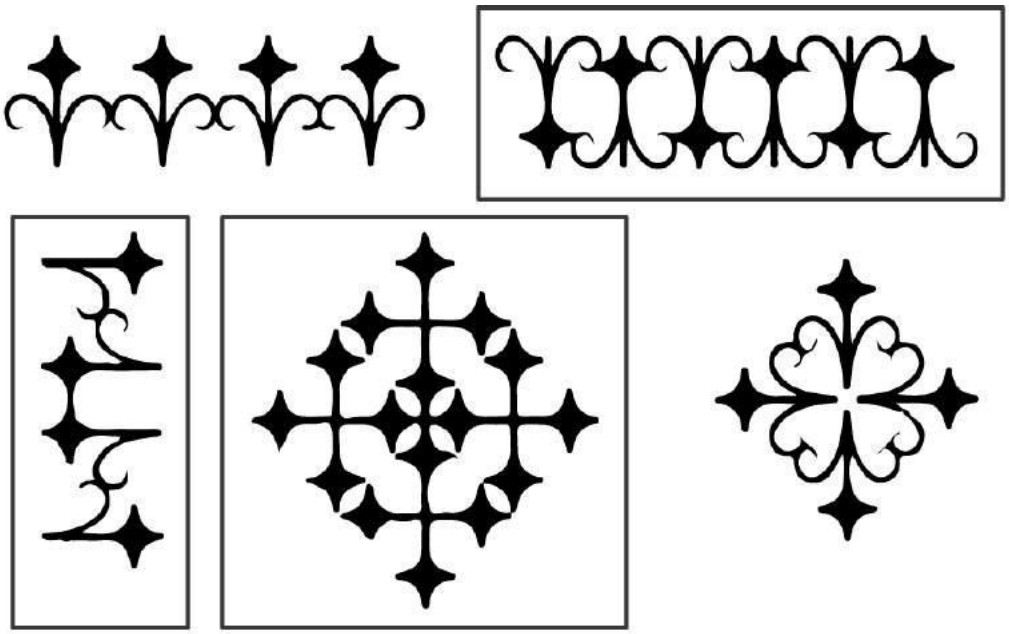

Question: 3
Fill up the blank boxes to complete the pattern.

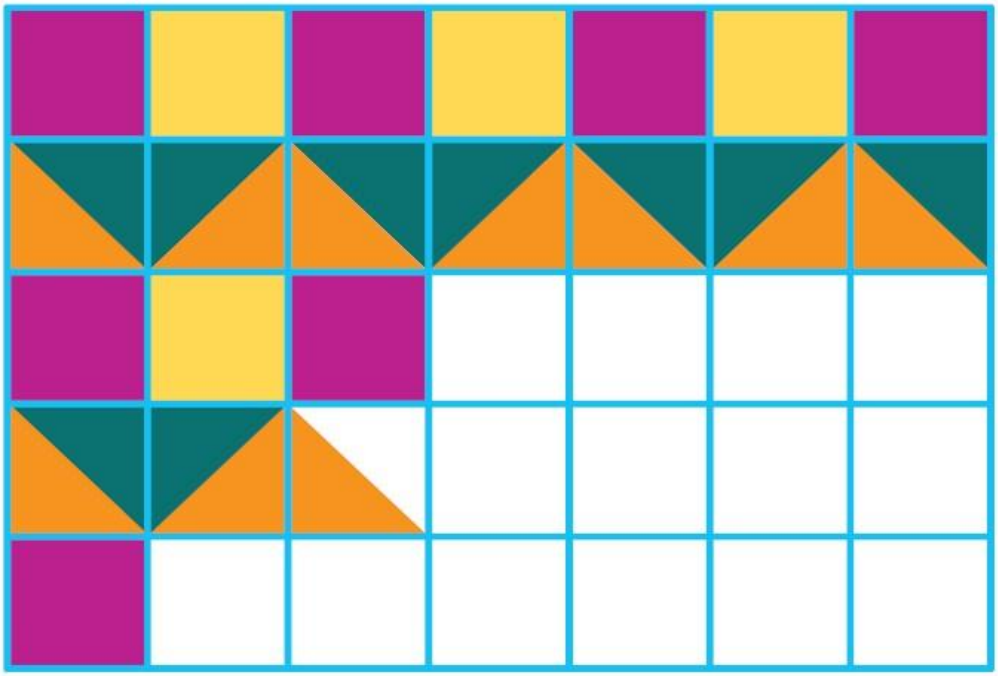

Answer:

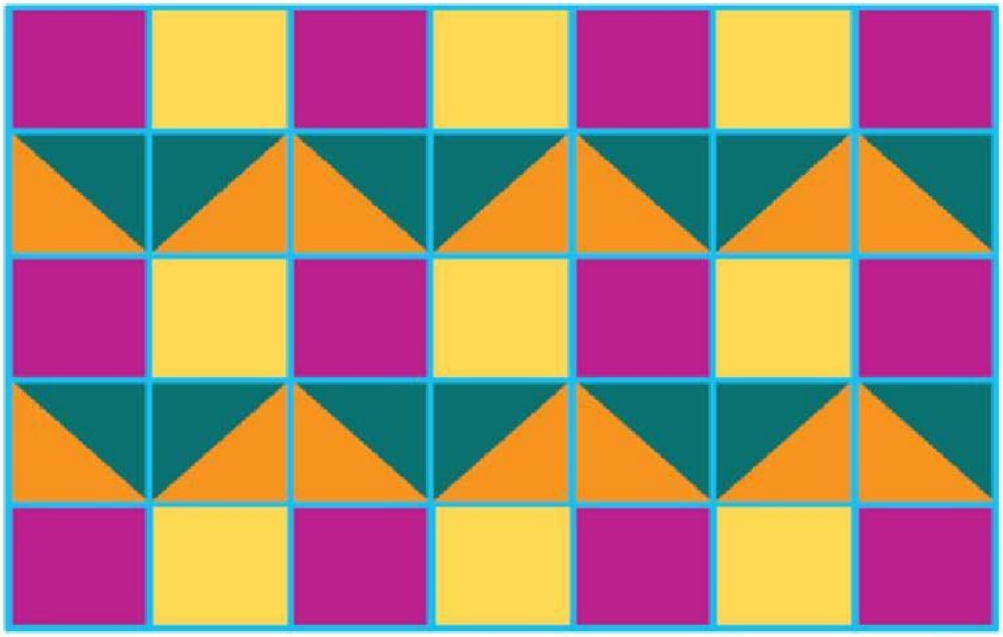

Question: 4

Now you also make some patterns with ↑ arrows in your notebook. Answer:

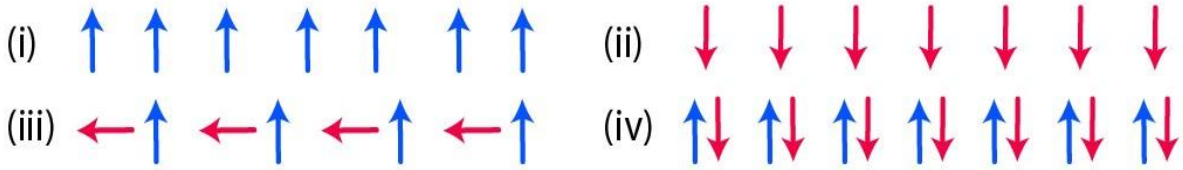

Question: 5
Look at the patterns and fill up the boxes.

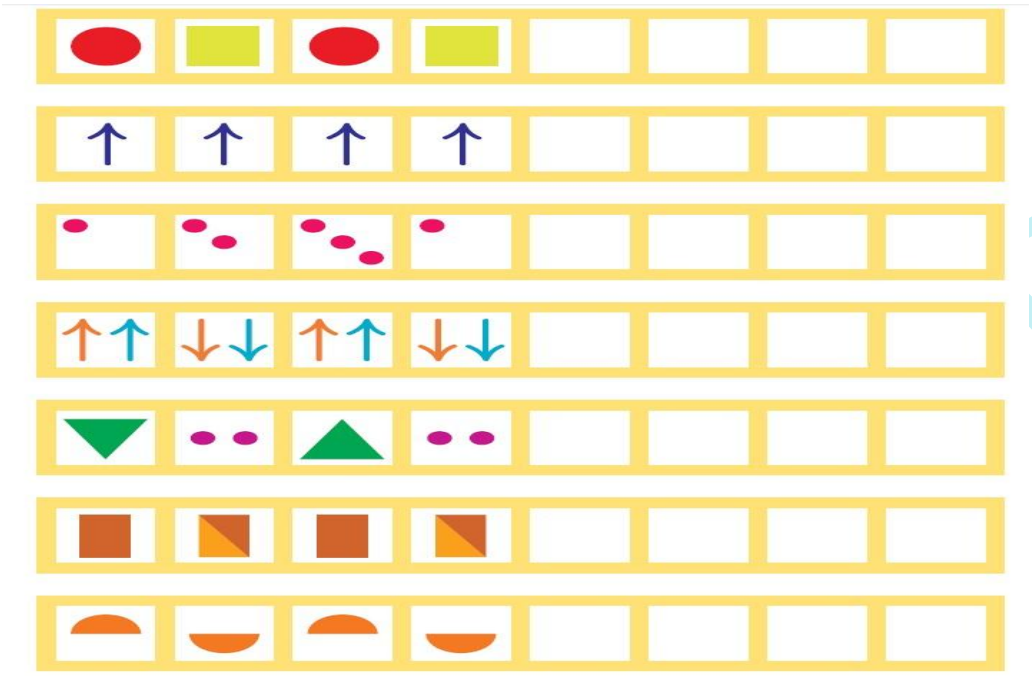

Answer:

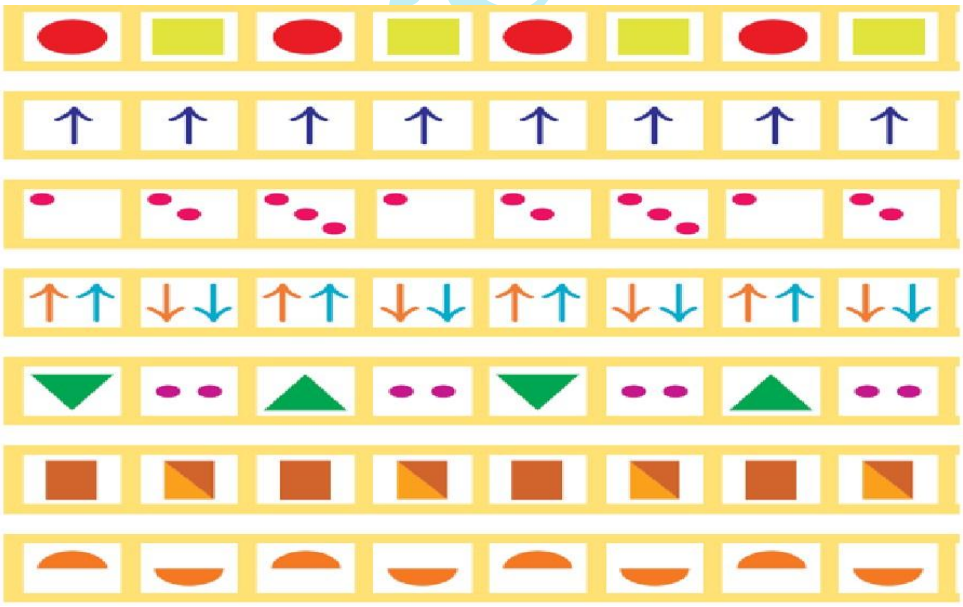

Number patterns

Question: 6

Let us look at some patterns with numbers. Fill the number in the blank space of each pattern.

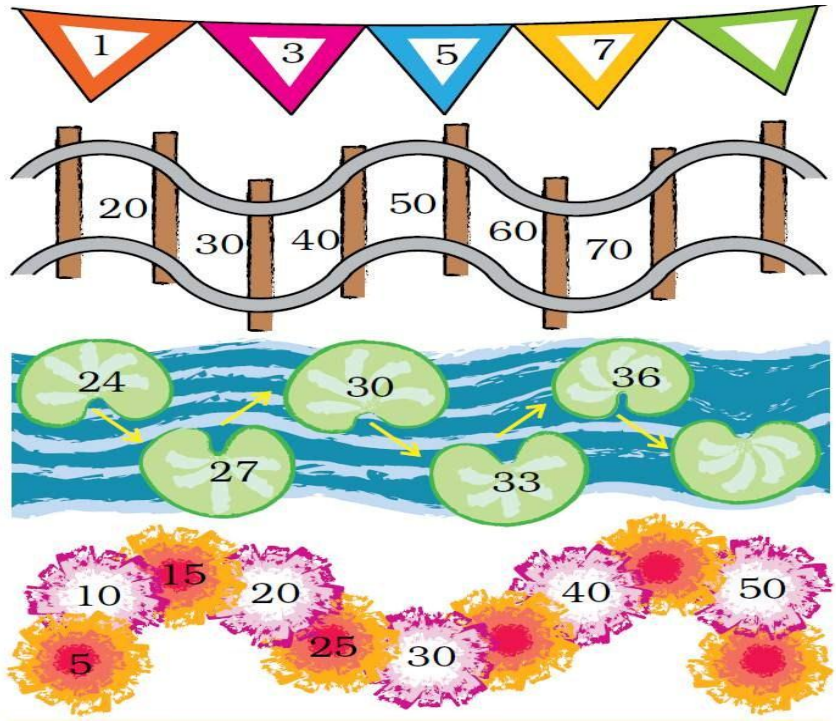

Answer:

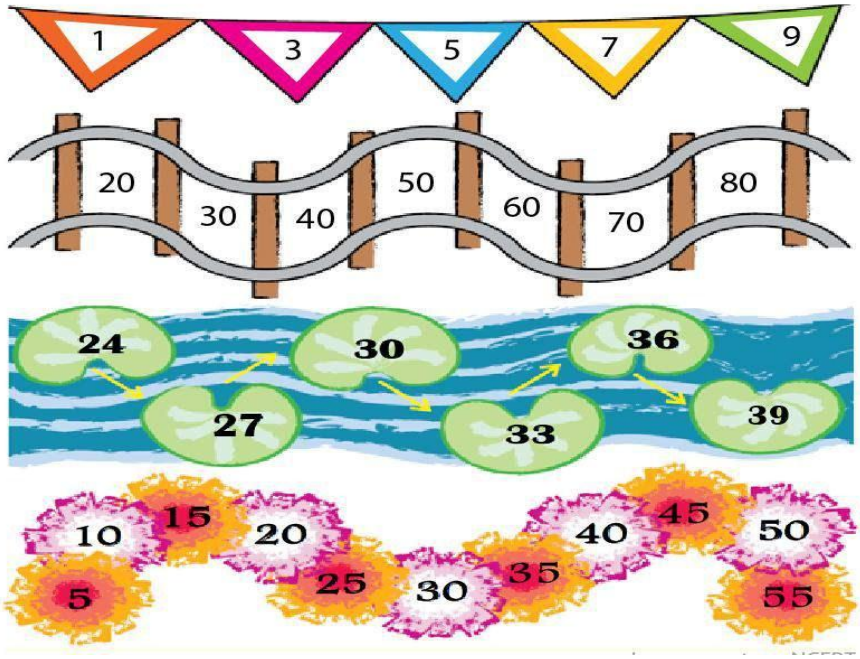

Question: 7

Titu frog jumps over two numbers and reaches the third number. Where will Titu go next? Make a ring on the other numbers.

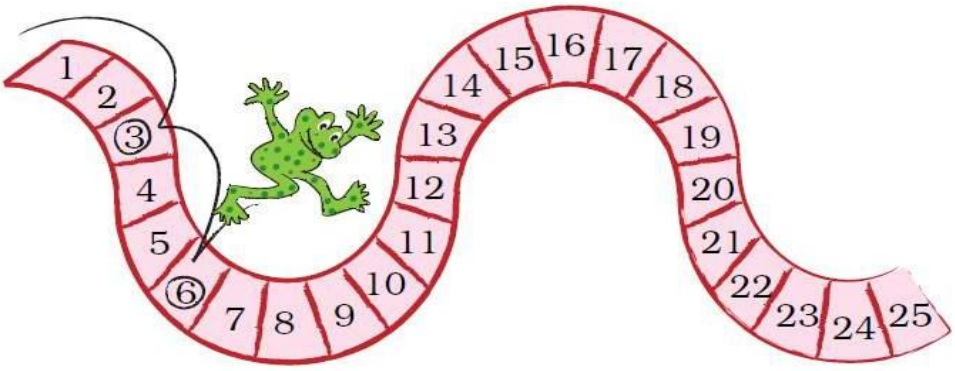

Answer:

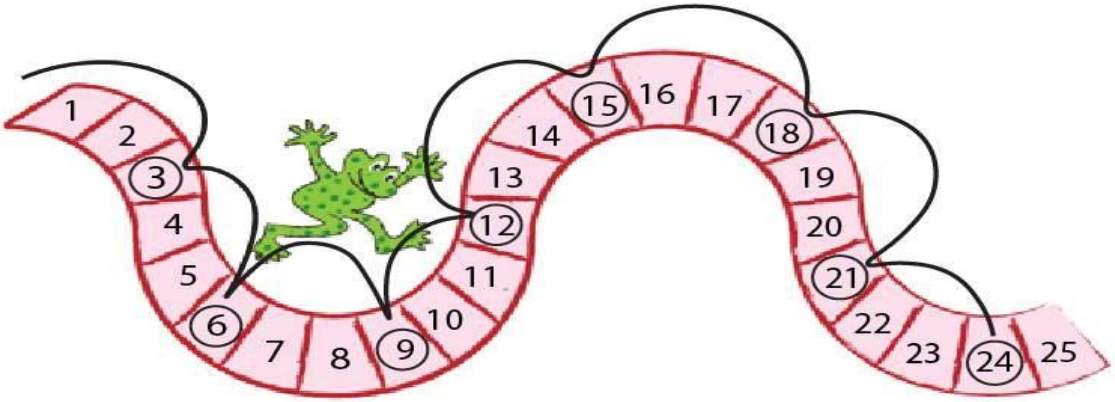

Question: 8
Titu jumps and gets on every 10th stone. Write the numbers on the stones.

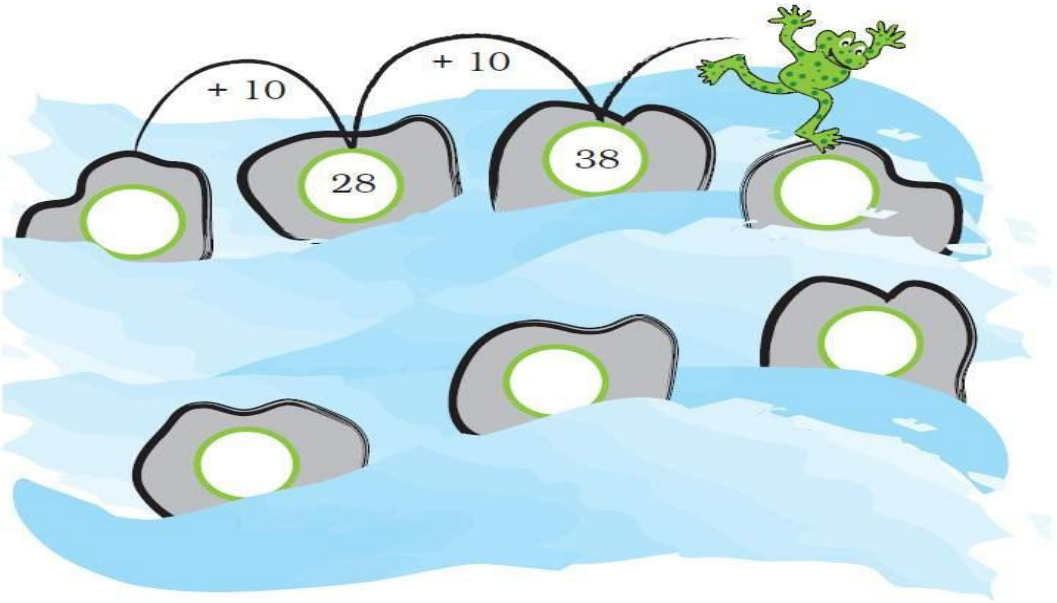

Answer:

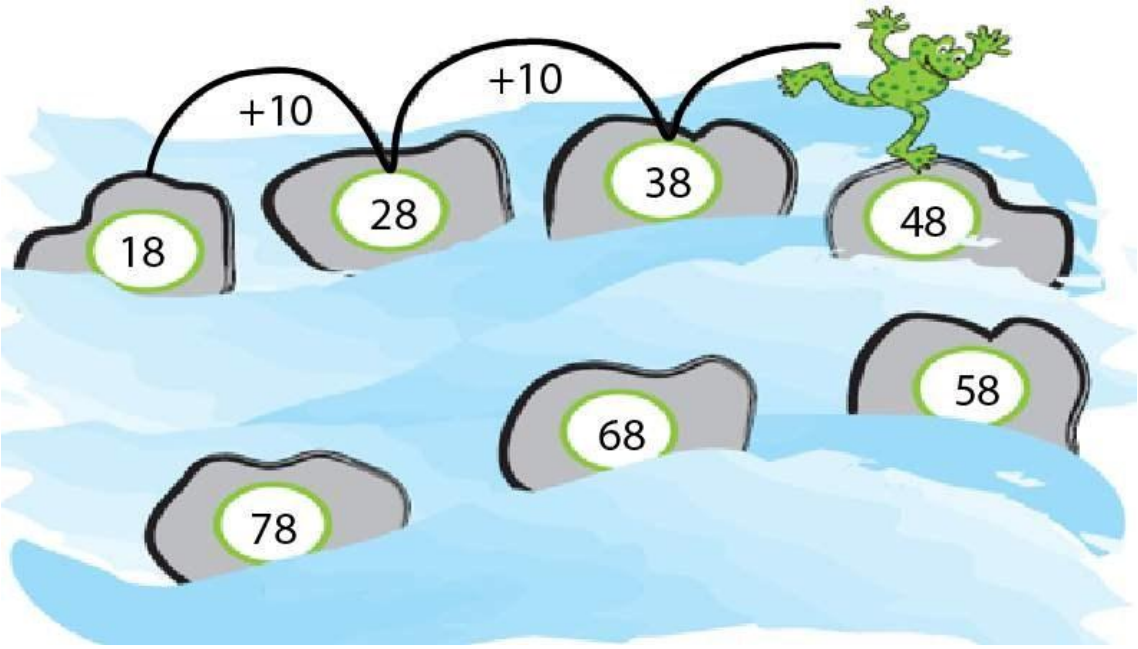

Question: 9
Read and write what comes next:

AA	BB	CC					
AB	CD	EF					
DAY	NIGHT	DAY					
1	2	1	2				
87	88	89					
20	30	40					
19	29	39					
2	5	8					
15	20	25					
18	21	24					
52	54	56					
5P	6Q	7R					
85	75	65					
55	50	45					
20	19	18					
40	38	36					

Answer:

AA	BB	CC	DD	EE	FF	GG	HH
AB	CD	EF	GH	IJ	KL	MN	OP
Day	Night	Day	Night	Day	Night	Day	Night
1	2	1	2	1	2	1	2
87	88	89	90	91	92	93	94
20	30	40	50	60	70	80	90
19	29	39	49	59	69	79	89
2	5	8	11	14	17	20	23
15	20	25	30	35	40	45	50
18	21	24	27	30	33	36	39
52	54	56	58	60	62	64	66
5P	6Q	7R	8S	9T	10U	11V	12W
85	75	65	55	45	35	25	15
55	50	45	40	35	30	25	20
20	19	18	17	16	15	14	13
40	38	36	34	32	30	28	26