When Bholu came with his camera, all he saw was the footprints of these animals.

Question: 1

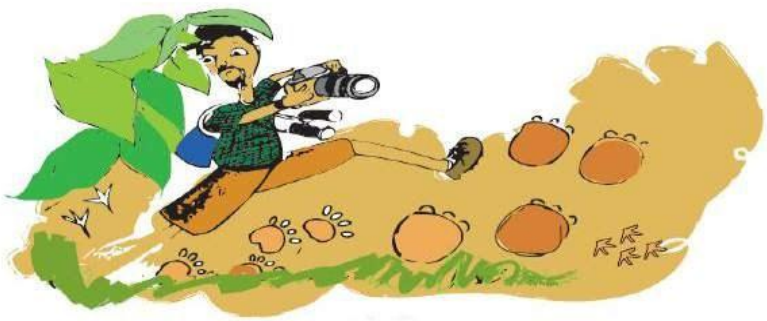

Can you match the animals with their footprints?

Answer:

Yes

Question: 2

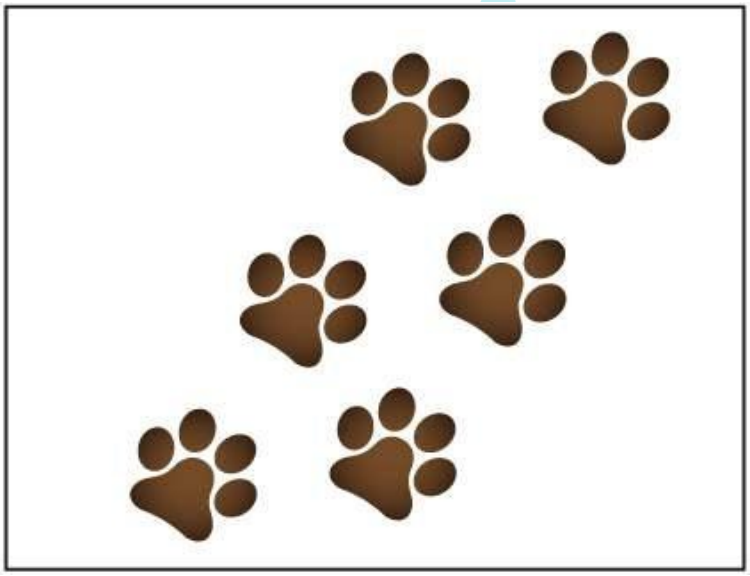

Draw the footprint of a dog in this box

Question: 3

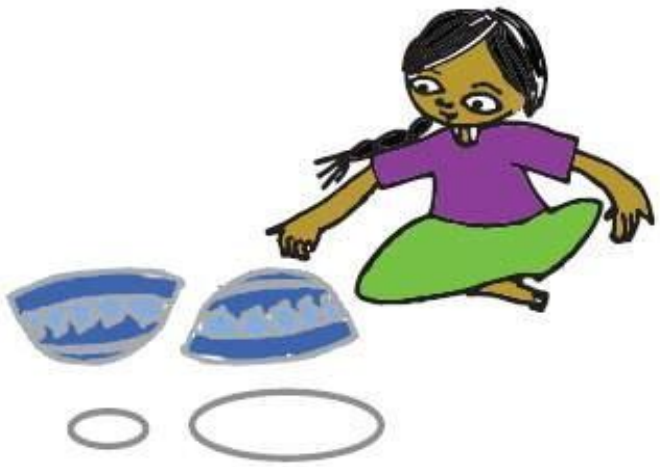

Roohi made two different traces of the same bowl.

(a) How did Roohi keep the bowl to get two different traces from it?
Answer:
Roohi traced the bowl by using brim and base of it, keeping in two different positions.

(b) Look for other things like Roohi's bowl which can give many different traces.
Answer:
The other things which give different traces are cups, glass, plates etc

Read and Draw

Tamanna and her mother are sitting on chairs.
Tamanna is reading a story book.
Her mother is reading a newspaper.
Tamanna and her mother are sitting on the opposite sides of a table.

edugross.com

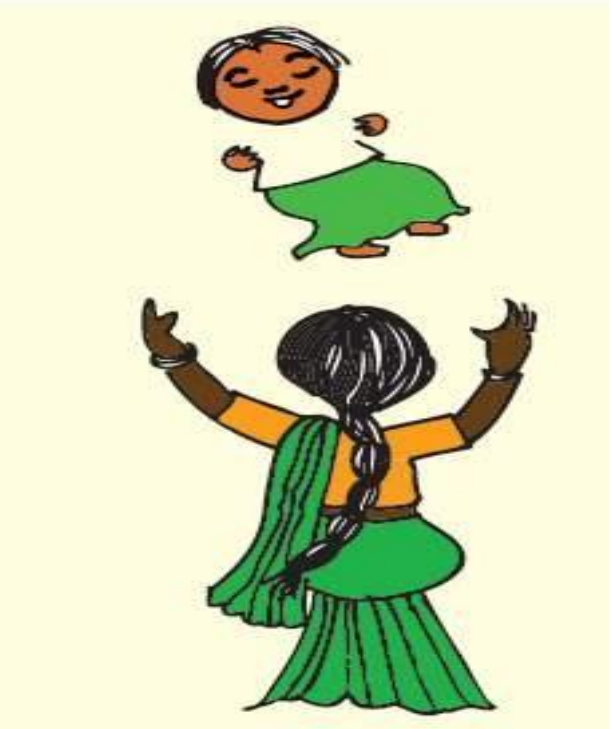

Question: 4

Draw the missing things in the picture.

Answer:
Draw table, books, newspaper and chairs.

Question: 5

Look at the shape of each trace you have made. See if it looks like any of the shapes given here. Write the name of the thing below the shape.

edugross.com

	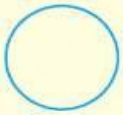	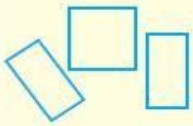	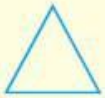	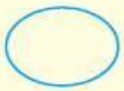
1.				
2.				
3.				
4.				
5.				
6.				
7.				
8.				

Answer:

	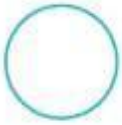	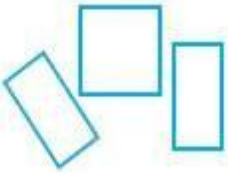	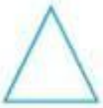	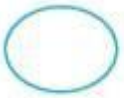
1	Chapati	Notebook	Cap	Potato
2	Bangles	Matchbox	Sharpner	Egg
3	Coins	Clock		Plate
4	Plates	Eraser		
5	Ladoo	Ticket		
6	Wheel	Glass		
7	Ball			

Tarani's Shapes

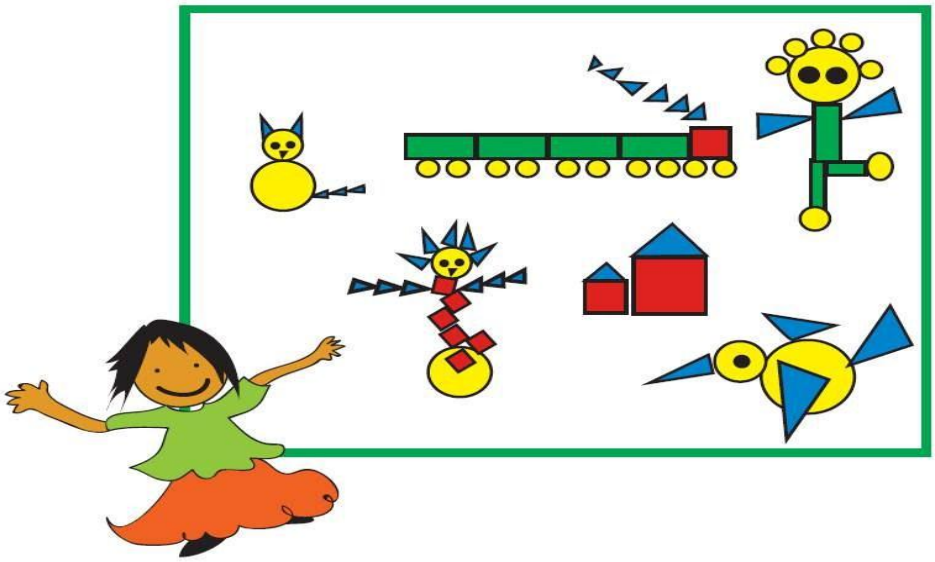

Tarani made a picture using different shapes.

Question: 6
Look at Tarani's picture and tell.

(a) How many 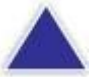 **S?**
Answer:
30 triangles

(b) How many 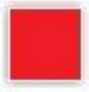 **S?**
Answer:
9 squares

(c) How many 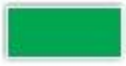 **S?**
Answer:
7 rectangles

(d) How many **S?**
Answer:
24 circles

edugross.com